Finding the percentage of a grid that is shaded: Worksheet 3.3

Name ..... Date ..... Score .....

Write the percent of the shaded portion for each problem.

1. 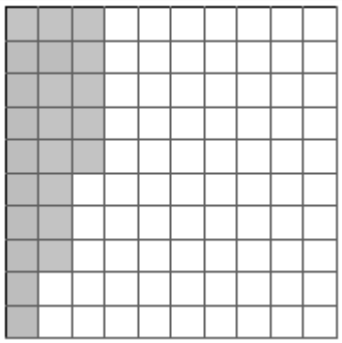

2. 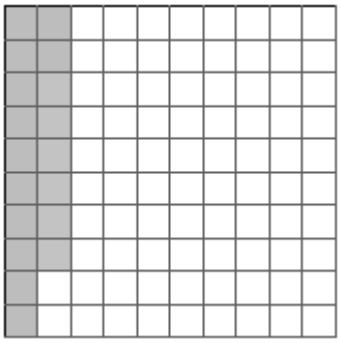

3. 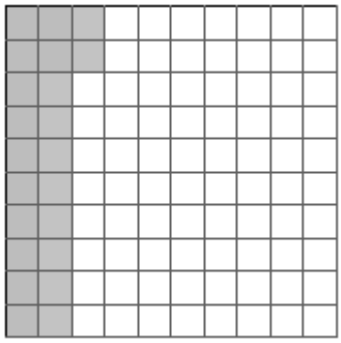

4. 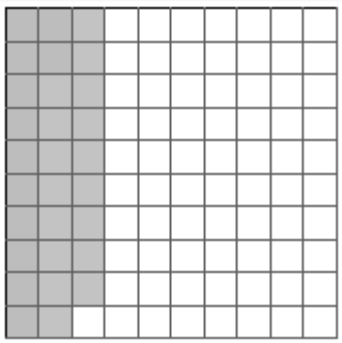

tutorialspoint
SIMPLY EASY LEARNING

5.

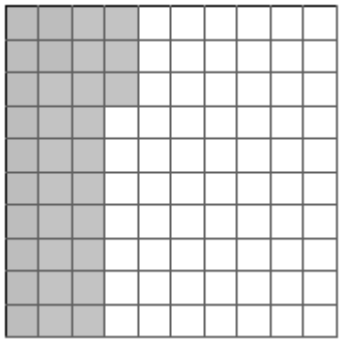

6.

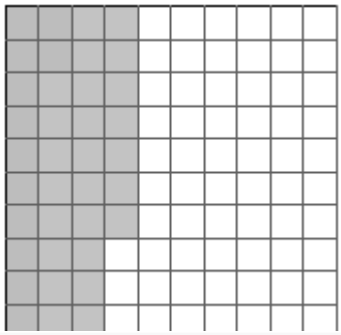

7.

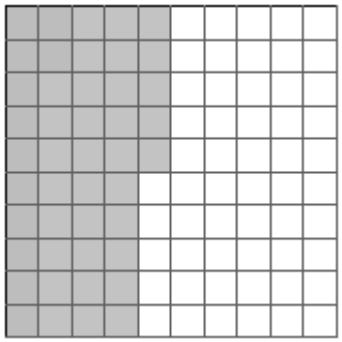

8.

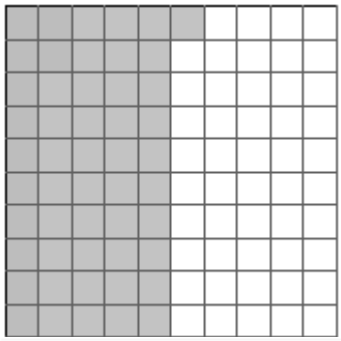

9.

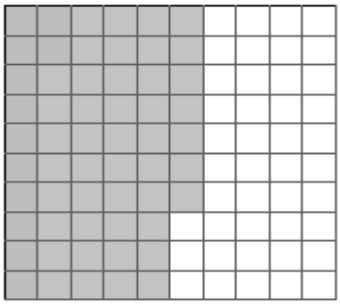

tutorialspoint
SIMPLY EASY LEARNING

10. 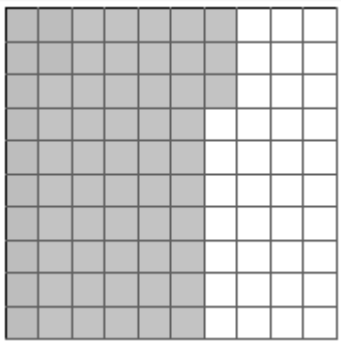

Solutions: Worksheet 3.3

1. 23%
2. 18%
3. 22%
4. 29%
5. 33%
6. 37%
7. 45%
8. 51%
9. 57%
10. 63%

tutorialspoint
SIMPLY EASY LEARNING